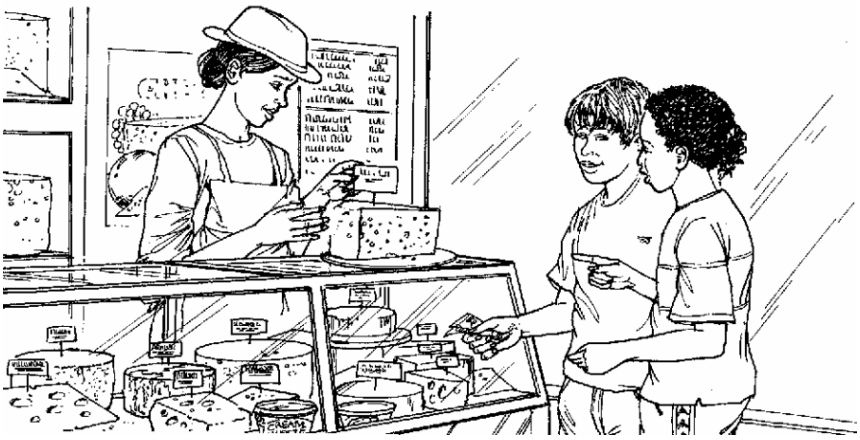

Cheddar cheese costs £7.50 for 1kg.

Marie buys 200 grams of cheddar cheese.

How much does she pay?

£

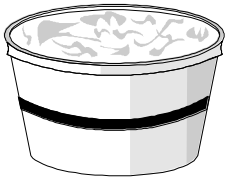

Cream cheese costs £3.60 for 1kg.

Robbie buys a pot of cream cheese for 90p.

How many grams of cream cheese does he buy?

Show your **method.** You may get a mark.

grams

2.

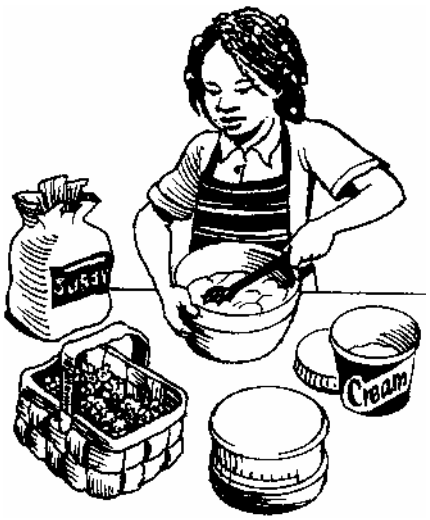

Here is a recipe for raspberry ice cream.

rasberry ice cream for 8 people
$\frac{1}{2}$ litre of cream
1kg rasberries
250g sugar

This recipe is for **8 people**.

Josie makes enough raspberry ice cream for **20 people**.

How much **cream** does she use?

1 **litre**

Fred makes raspberry ice cream in the same way.

He uses **3½ kg** of **raspberries**.

How much **sugar** does he use?

Show your **method.** You may get a mark.

g